My Playskool

© Copyright 2022 **My Playskool**. All Rights Reserved.

Numeracy Skills Worksheets

Count and write the number of objects below?

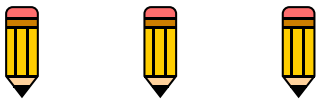

.....

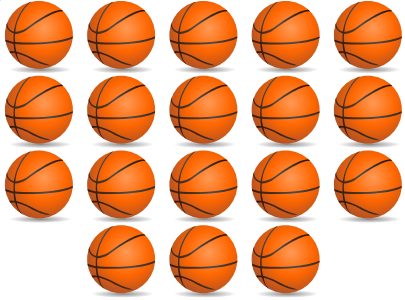

.....

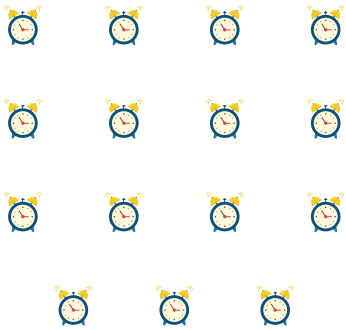

.....

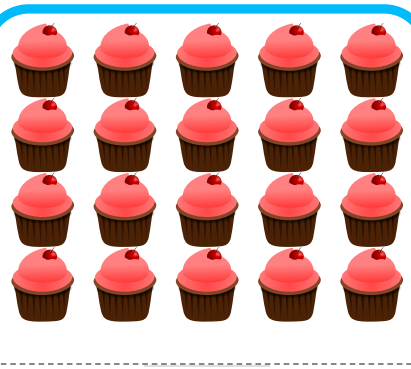

.....

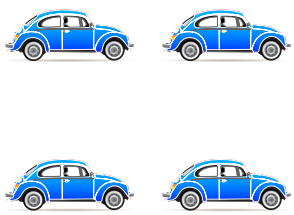

.....